Mystery Money Grid (Euro)

Can you work out what the missing coins are?

	€ 0.54	€ 0.82	€ 0.48	€ 0.35	€ 0.60	€ 0.49
€ 0.39	20 EURO CENT	2 EURO CENT	1 EURO CENT	1 EURO CENT		
€ 0.32	1 EURO CENT		5 EURO CENT		5 EURO CENT	10 EURO CENT
€ 0.55	2 EURO CENT	20 EURO CENT			20 EURO CENT	2 EURO CENT
€ 0.95	20 EURO CENT		20 EURO CENT	20 EURO CENT	5 EURO CENT	
€ 0.45	10 EURO CENT	20 EURO CENT	1 EURO CENT	2 EURO CENT		
€ 0.62	1 EURO CENT		20 EURO CENT	1 EURO CENT		10 EURO CENT

interactiveResources
www.interactive-resources.co.uk

Mystery Money Grid (Euro)

Can you work out what the missing coins are?

	€ 0.54	€ 0.82	€ 0.48	€ 0.35	€ 0.60	€ 0.49
€ 0.39	20	2	1	1	10	5
€ 0.32	1	10	5	1	5	10
€ 0.55	2	20	1	10	20	2
€ 0.95	20	10	20	20	5	20
€ 0.45	10	20	1	2	10	2
€ 0.62	1	20	20	1	10	10

interactiveResources
www.interactive-resources.co.uk