Mystery Money Grid

Can you work out what the missing coins are?

	£0.64	£1.15	£0.76	£1.54	£1.29	£0.13
£0.71		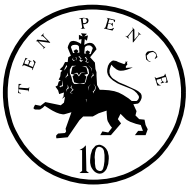	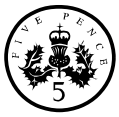	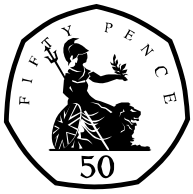		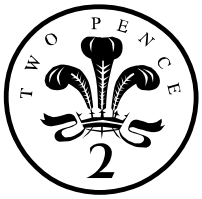
£0.35	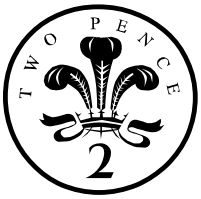			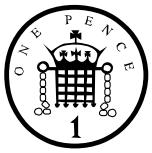	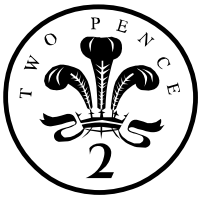	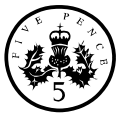
£1.33	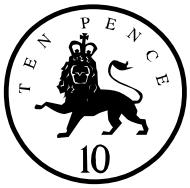	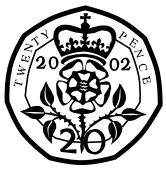		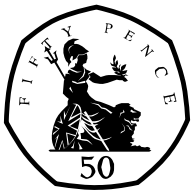	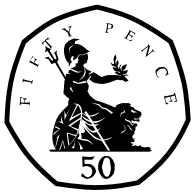	
£0.48		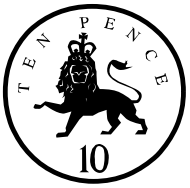	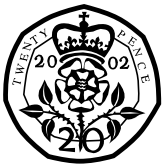		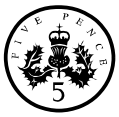	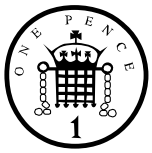
£1.32		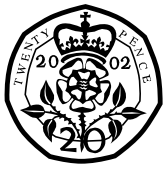	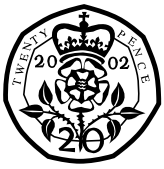	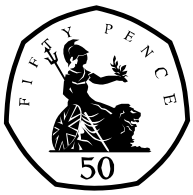	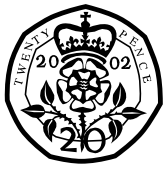	
£1.32		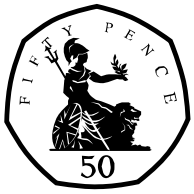	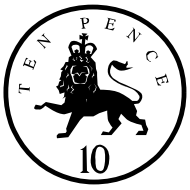	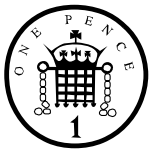		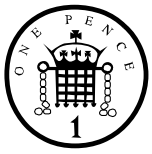

interactiveResources
www.interactive-resources.co.uk

Mystery Money Grid

Can you work out what the missing coins are?

	£0.64	£1.15	£0.76	£1.54	£1.29	£0.13
£0.71	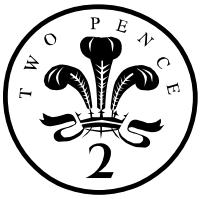	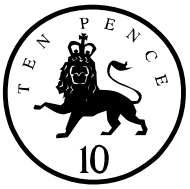	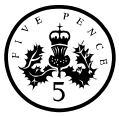	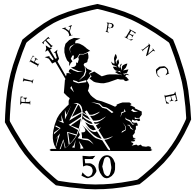	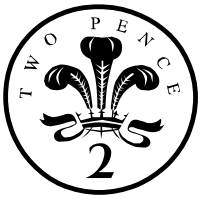	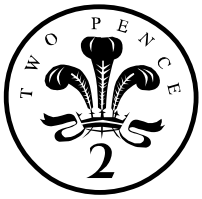
£0.35	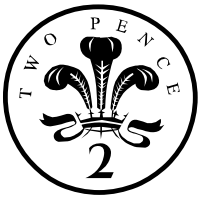	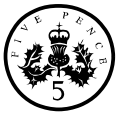	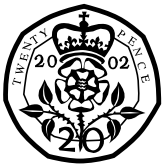	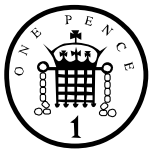	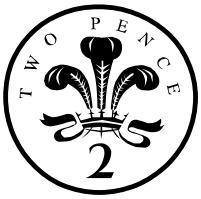	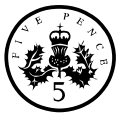
£1.33	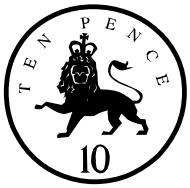	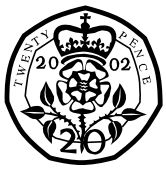	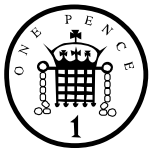	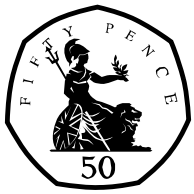	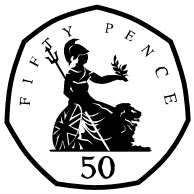	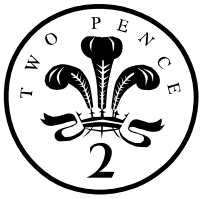
£0.48	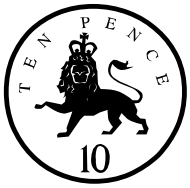	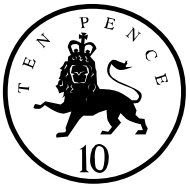	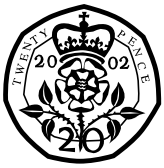	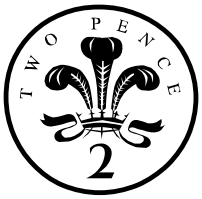	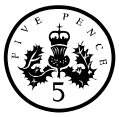	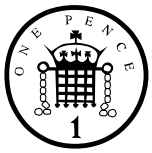
£1.32	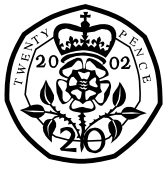	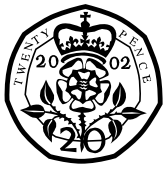	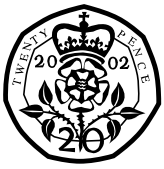	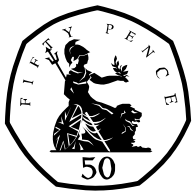	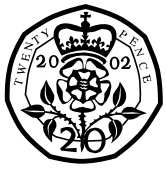	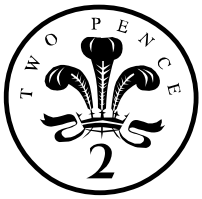
£1.32	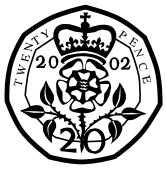	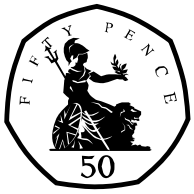	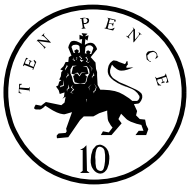	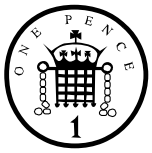	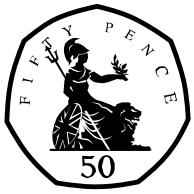	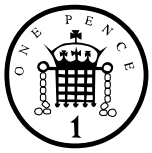

interactiveResources
www.interactive-resources.co.uk