Mystery Money Grid

Can you work out what the missing coins are?

	£0.29	£0.42	£0.38	£0.38	£0.25	£0.15
£0.37	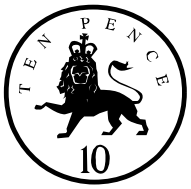		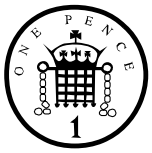	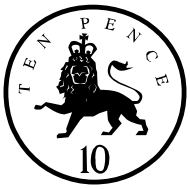		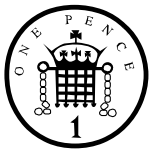
£0.32	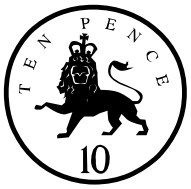	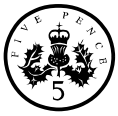	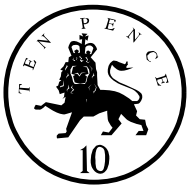		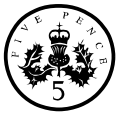	
£0.29		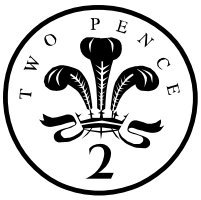	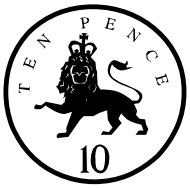	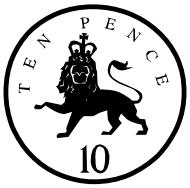	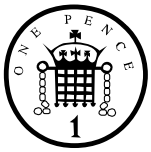	
£0.25		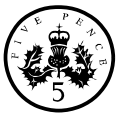	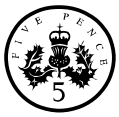	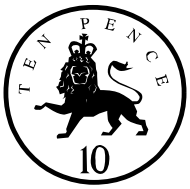		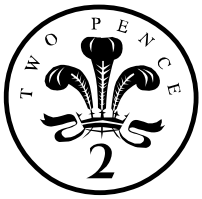
£0.39	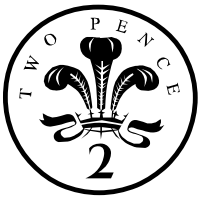	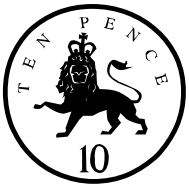	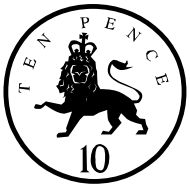	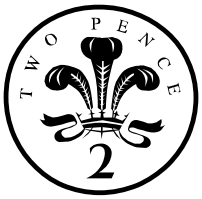		
£0.25			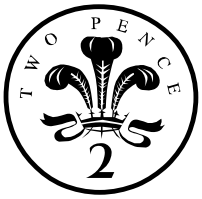	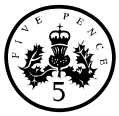	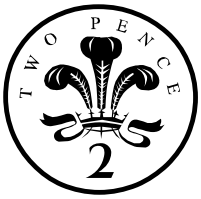	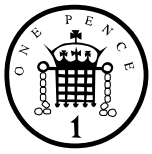

interactiveResources
www.interactive-resources.co.uk

Mystery Money Grid

Can you work out what the missing coins are?

	£0.29	£0.42	£0.38	£0.38	£0.25	£0.15
£0.37	TEN PENCE 10	TEN PENCE 10	ONE PENCE 1	TEN PENCE 10	FIVE PENCE 5	ONE PENCE 1
£0.32	TEN PENCE 10	FIVE PENCE 5	TEN PENCE 10	ONE PENCE 1	FIVE PENCE 5	ONE PENCE 1
£0.29	ONE PENCE 1	TWO PENCE 2	TEN PENCE 10	TEN PENCE 10	ONE PENCE 1	FIVE PENCE 5
£0.25	ONE PENCE 1	FIVE PENCE 5	FIVE PENCE 5	TEN PENCE 10	TWO PENCE 2	TWO PENCE 2
£0.39	TWO PENCE 2	TEN PENCE 10	TEN PENCE 10	TWO PENCE 2	TEN PENCE 10	FIVE PENCE 5
£0.25	FIVE PENCE 5	TEN PENCE 10	TWO PENCE 2	FIVE PENCE 5	TWO PENCE 2	ONE PENCE 1

interactiveResources
www.interactive-resources.co.uk